Flashback 4

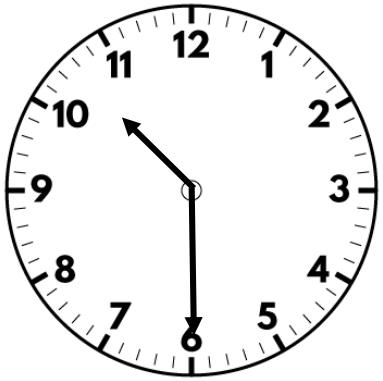

1)

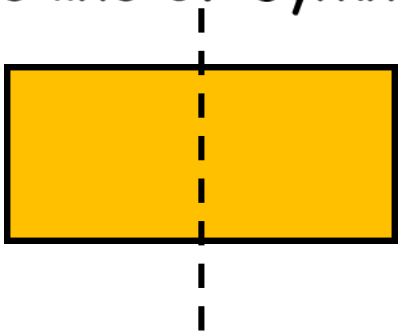

Is the line of symmetry correct?

2)

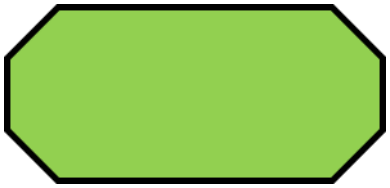

Name the shape.

3) Complete the number sentence.

$$4 + 4 = 4 \times \square$$

4) Write 84 in words.

Flashback 4

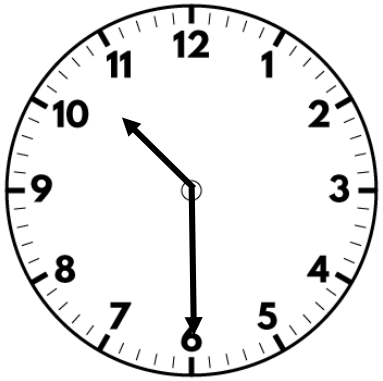

1)

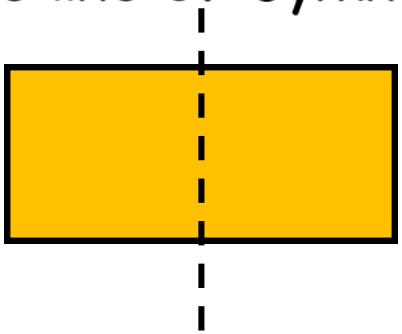

Is the line of symmetry correct?

Yes

2)

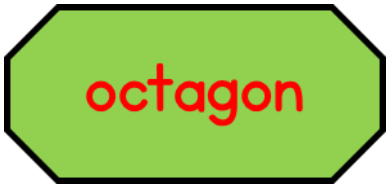

Name the shape.

octagon

3) Complete the number sentence.

$4 + 4 = 4 \times \boxed{2}$

4) Write 84 in words. eighty-four

White Rose Maths